




Happy Maps



1. Which way should the Flurb step to get to the fruit?



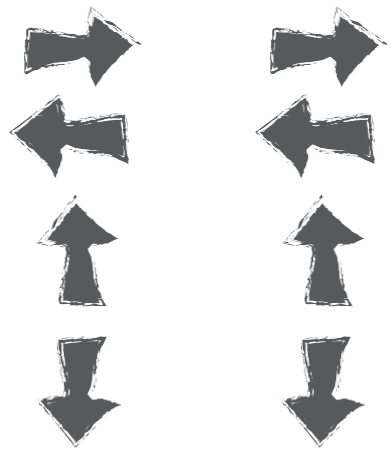
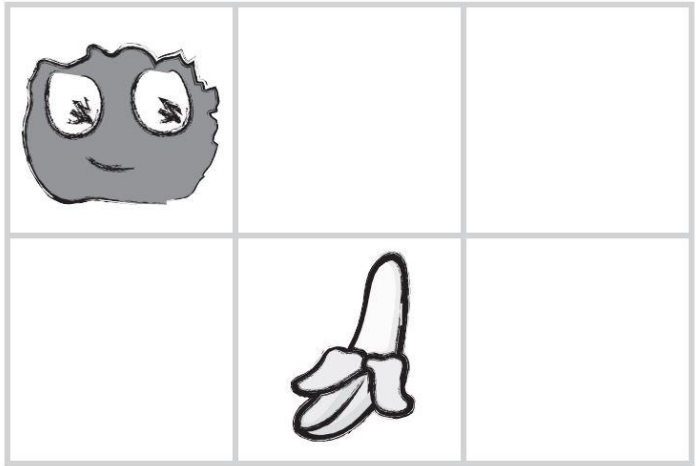
2. Which way should the Flurb step to get to the fruit?



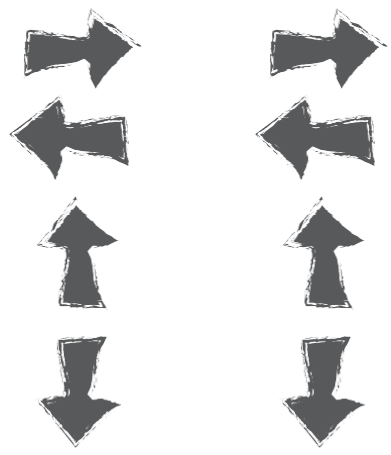

Happy Maps



3. Which two ways should the Flurb step to get to the fruit?





4. Which two ways should the Flurb step to get to the fruit?




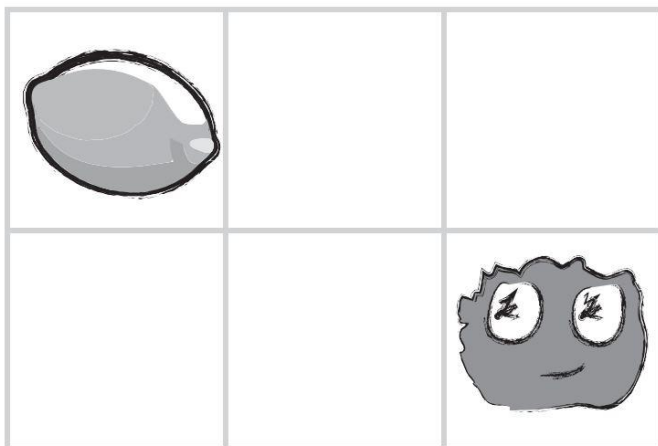
Happy Maps



5. What should the Flurb do to get to the fruit?



6. What should the Flurb do to get to the fruit?



Name(s) _____ Period _____ Date _____

Happy Maps



